HW1 Molecular Programming

MPRI 2.11.1

16.09.2020 - **Due on Wed. 23/09 before 16:15**

You are asked to complete the exercise marked with a [★] and to send me your solutions to:
nicolas.schabanel@ens-lyon.fr
as a PDF file named **HW1-Lastname.pdf** on **Wed. 23/09 before 16:15**.

■ **Exercise 1 (Algorithmic Self-Assembly).** Recall that the self-assembly process consists in, given a finite tileset (with infinitely many tiles of each type), starting from the seed tile (marked with a ★), glueing tiles with matching colors to the current aggregate so that each new tile is attached by at least *two* links to the aggregate (either on the same border or on two borders). Recall that a shape is *final* if no tiles can be attached to it anymore.

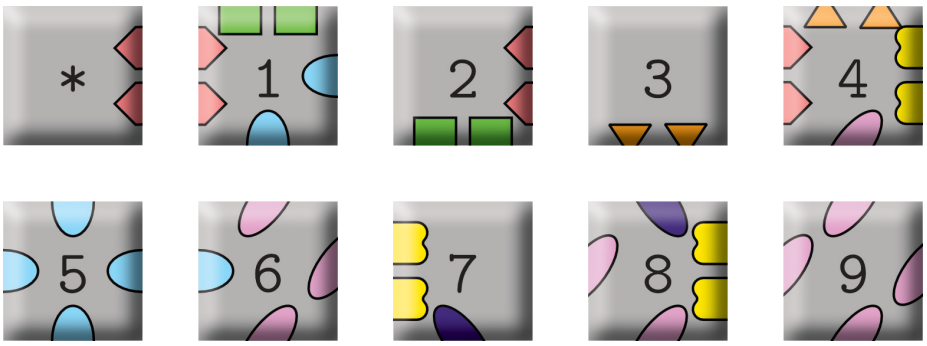

► ***Question* 1.1)** *What is the exact family of final shapes self-assembled by the following tileset? (No proof nor justification is asked.) Indicate the local order of assembly by drawing arrows over the tiles of a generic final shape. Which are the two competing tiles that decide the size of the resulting final shape?*

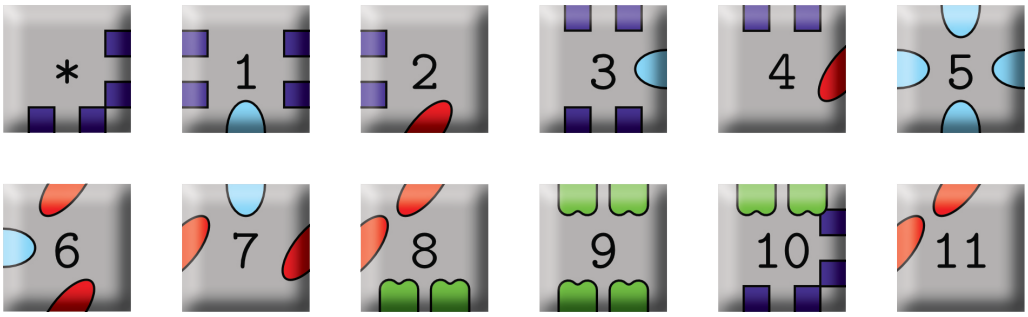

[★] Exercise 2. What is the family of shapes built by this tileset at temperature $T^\circ = 2$? *(no justification asked)*

Indicate the assembly order with arrows[1] on a generic production. Is this a well-ordered tileset?

[1] Draw an arrow $(i,j) \rightarrow (i',j')$ iff tile (i,j) is attachedbefore tile (i',j'): for instance, 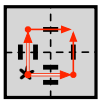

■ **Exercise 3.** Assume a random Poisson model where the random time X between two consecutive appearances of a tile of a given type τ at a given empty location follows an exponential law: $p(x) = c \cdot e^{-cx}$ where $c > 1$ is the concentration of the tiles of type τ. We want to prove the following theorem:

Theorem 1 (Adleman et al, 2001). *Consider an ordered tile system $\mathcal{T}$ that assembles deterministically a single shape S. Let $\prec$ be the partial order of the assembly, i.e. such that $(i,j) \prec (k,l)$ if the tile at position (i,j) is attached before the tile at (k,l) by $\mathcal{T}$. With very high probably, the assembly time of a shape S by $\mathcal{T}$ is:*

$$O(\gamma \times \text{rank}(S))$$

where γ only depends on the concentrations and rank(S) *is the highest rank in the shape S (i.e. the length of the longest path in $\prec$).*

▶ ***Question* 3.1)** *Let X be an exponential random variable such that $p(X = x) = ce^{-cx}$ for all real $x \geqslant 0$, for some $c > 0$. Show that X is* memoryless, *i.e. for all $u, t \geqslant 0$,*

$$p(X = t + u | X \geqslant u) = p(X = t)$$

Let T be the assembly time of the shape S, i.e. the time at which the last tile of shape S is attached. Let $X_{i,j}$ be the independant exponential random variable for the time between two consecutive appearances of the tile to be attached at position (i,j) in S. We denote by $w(P)$ the random variable for the weight of a $\prec$-path P, defined as: $w(P) = \sum_{(i,j)\in P} X_{i,j}$.

▶ ***Question* 3.2)** *Show that:*

$$T = \max_{\prec\text{-path } P} w(P)$$

▷ Hint. *Proceed by recurrence on the rank of the tiles and show that for all tile (i,j), its assembly time is the random variable $T_{ij} = \max_{\prec\text{-path } P \text{ from } (0,0) \text{ to } (i,j)} w(P)$.*

▶ ***Question* 3.3)** *Let $X_1, \ldots, X_\ell$ be ℓ independent exponential variables s.t. $p(X_i = x) = c_i e^{-c_i x}$ with $c_i > 1$. Show that there is γ which depends only of* $\min_i c_i$ *such that: for all $n \geqslant \ell$,*

$$\Pr\{X_1 + \cdots + \ell \geqslant \gamma \cdot n\} \leqslant 1/4^\ell \cdot e^{-\gamma(n-\ell)}$$

▷ Hint. *Note that $\mathbb{E}[e^{X_i}] < \infty$ and apply Markov inequality to $Z = e^{X_1 + \cdots + X_\ell}$.*

▶ ***Question* 3.4)** *Conclude.*

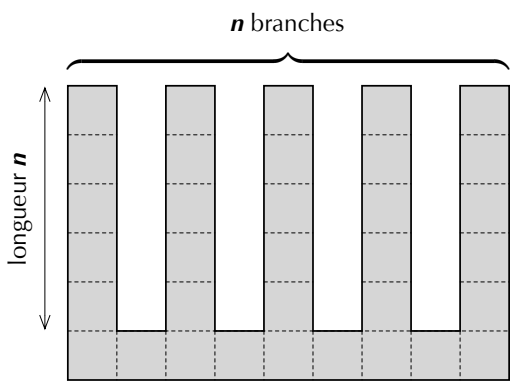

■ **Exercise 4.** Propose a staged assembly scheme at temperature $T^\circ = 1$ of the shape family E of candelabrums with n branches of length n.

Describe the tiles, glues, their number, the number of stages and the number of different bechers needed. Give an illustration of the stages to build a generic production.

■ **Exercise 5 (Turns).**

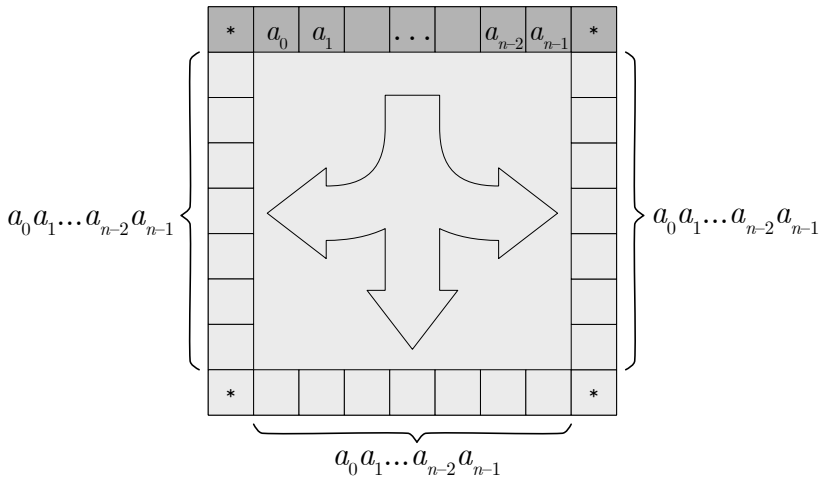

Figure 1: Question 5.1: All turns

► ***Question* 5.1*)*** *Provide a fixed tile set which at temperature $T^\circ = 2$ assembles from a top line of $n+2$ seed tiles encoding n bits surrounded by ★, into a $(n+2)\times(n+2)$-square where these n bits are copied on its right , left and bottom sides as shown on figure 1. How many tiles do you have?*

No justification asked, just provide a large enough typical assembly together with its assembly order.